Solving a Mixed Up Problem

Student Handout
Instructions: Draw the solution below each equation.

Name (s):

1. 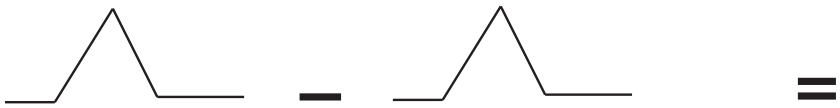

2. 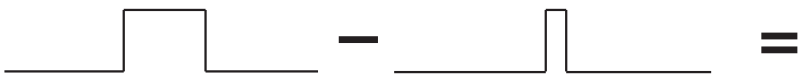

Solving a Mixed Up Problem

3. 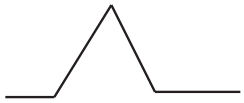 + 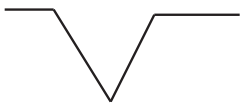 =

4. 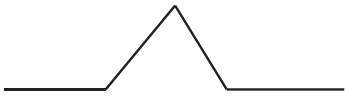 − 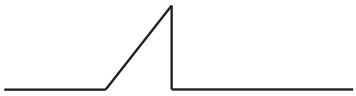 =

5. 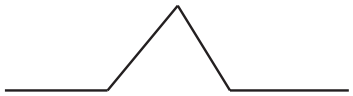 + 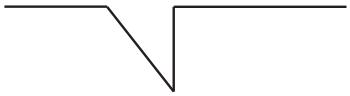 =

6. 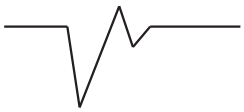 − 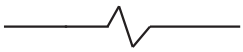 =

7. 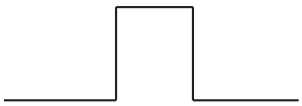 + 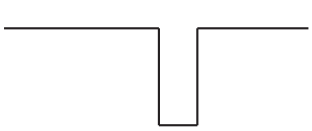 =

8. 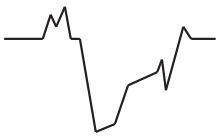 + 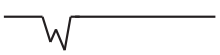 =

Solving a Mixed Up Problem

9.

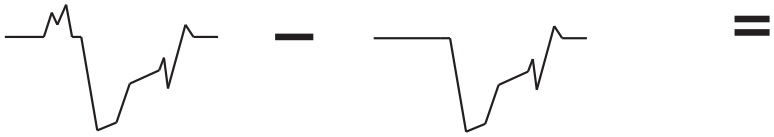

10.

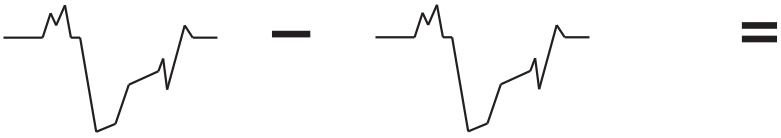

11.

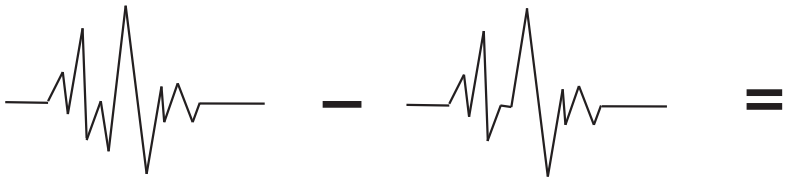